MOVIE MATH

FOXX THEATER

SHOWTIMES

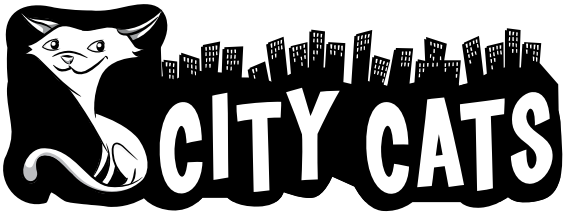

9:00 a.m. 12:00 p.m. 3:00 p.m.
6:00 p.m. 9:00 p.m.

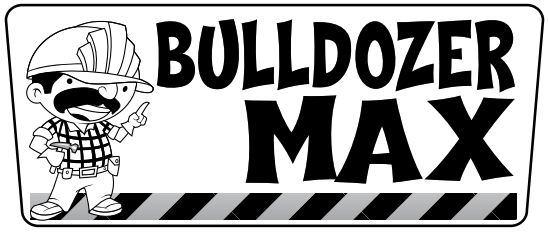

11:30 a.m. 1:00 p.m. 2:30 p.m.
4:00 p.m. 6:00 p.m.

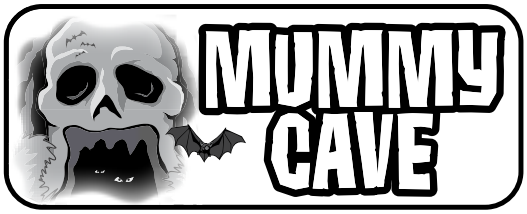

9:30 a.m. 11:30 a.m. 1:30 p.m.
3:30 p.m. 5:30 p.m.

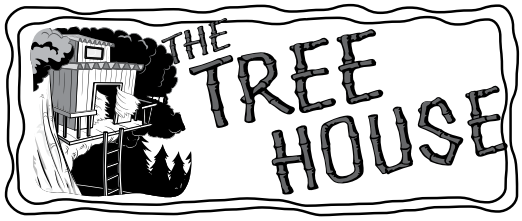

12:00 p.m. 2:30 p.m. 5:00 p.m.
7:30 p.m. 10:00 p.m.

© Lakeshore

MOVIE MATH

CITY CATS
Begins at 9:00 a.m.
Ends at 11:30 a.m.

CITY CATS
Begins at 9:00 a.m.
Ends at 11:30 a.m.

CITY CATS
Begins at 9:00 a.m.
Ends at 11:30 a.m.

CITY CATS
Begins at 9:00 a.m.
Ends at 11:30 a.m.

CITY CATS
Begins at 9:00 a.m.
Ends at 11:30 a.m.

CITY CATS
Begins at 9:00 a.m.
Ends at 11:30 a.m.

CITY CATS
Begins at 9:00 a.m.
Ends at 11:30 a.m.

CITY CATS
Begins at 9:00 a.m.
Ends at 11:30 a.m.

© Lakeshore

MOVIE MATH

FOXX THEATER

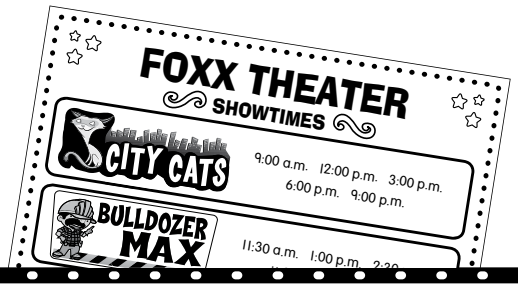

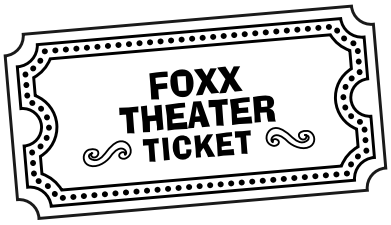

Use showtimes & tickets to answer the questions:

❶ It is 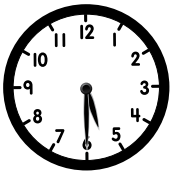 . What movie is starting?

_____

❷ What movie **starts** at 4:00 p.m.?

_____

❸ Look at your 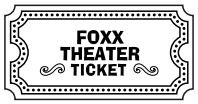

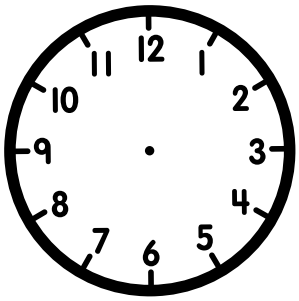

. What time does the movie **begin**?

Write the time. Then draw it on the clock.

●

●

_____

❹ Look at your 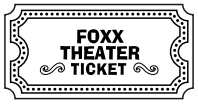

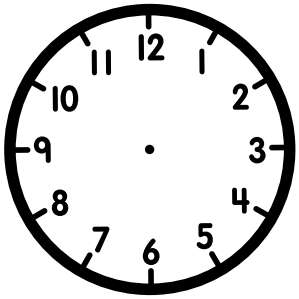

. What time does the movie **end**?

Write the time. Then draw it on the clock.

●

●

_____

©Lakeshore

MOVIE MATH

ANSWER KEY

1. Mummy Cave

2. Bulldozer Max

3.

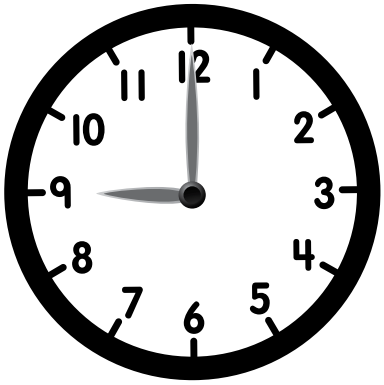

9:00 a.m.

4.

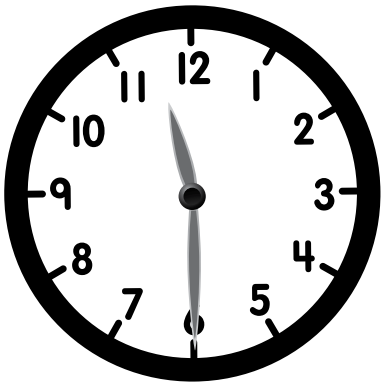

11:30 a.m.

© Lakeshore